Name : _____

Topic: Math – Shapes and Patterns

SCHOOLKID.PH
http://www.schoolkid.ph

Contributor : RFAquino

DIRECTIONS: Circle the shapes that are the same shape as the shaded shape

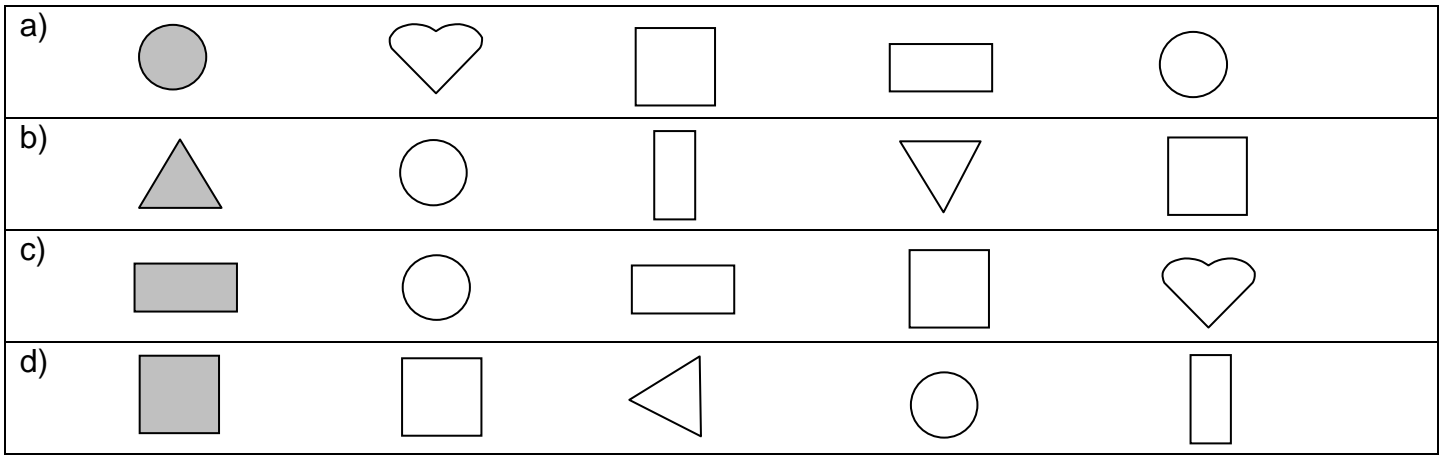

DIRECTIONS: Put a ✓ on all the rectangles.

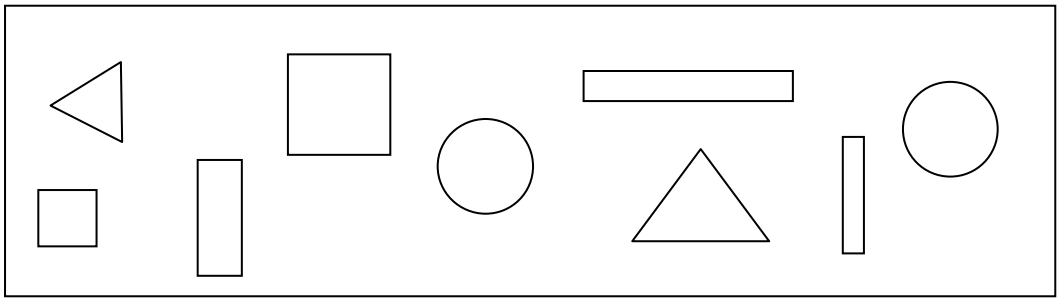

DIRECTIONS: Put a **X** on all the shapes that are not rectangles.

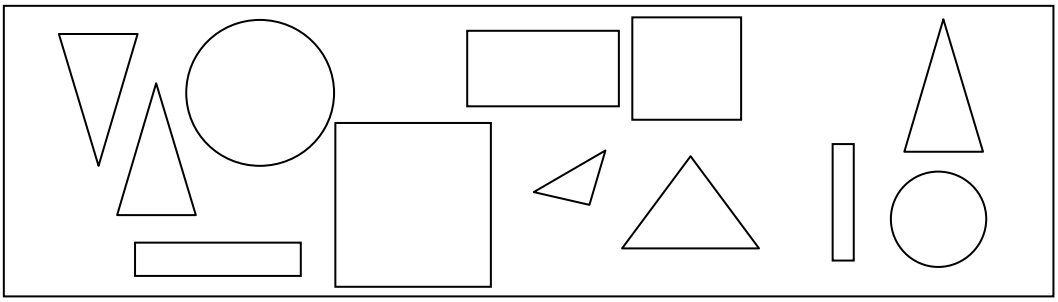

Copyright 2009 www.schoolkid.ph All Rights Reserved. For Personal Use Only.