Name : _____

Topic: Math – Identifying Angles

SCHOOLKID.PH
http://www.schoolkid.ph
Contributor : RFAquino

Directions: Mark all angles inside each shape. Write the number of sides and angles.

| | Number of Sides | Number of Angles |
|---|---|---|
| a) 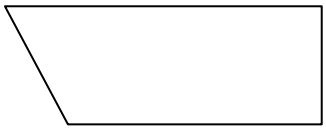 | | |
| b) 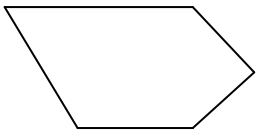 | | |
| c) 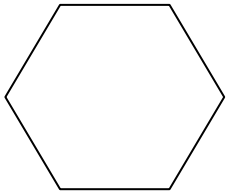 | | |
| d) 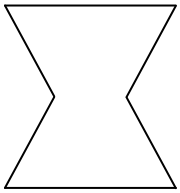 | | |
| e) 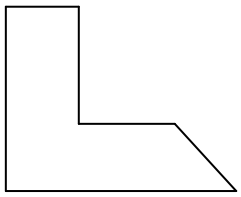 | | |

Copyright 2012 www.schoolkid.ph All Rights Reserved. For Personal Use Only.