Name : _____

Topic: Math –Word Problems – Nets of Solids

SCHOOLKID.PH
http://www.schoolkid.ph

Contributor : RFAquino

DIRECTIONS: Complete the table.

Solid	Name of Solid	Number of Faces	Shapes of Faces
	Cube		
		5	
	Pyramid	5	
	Cuboid		Square / Rectangle

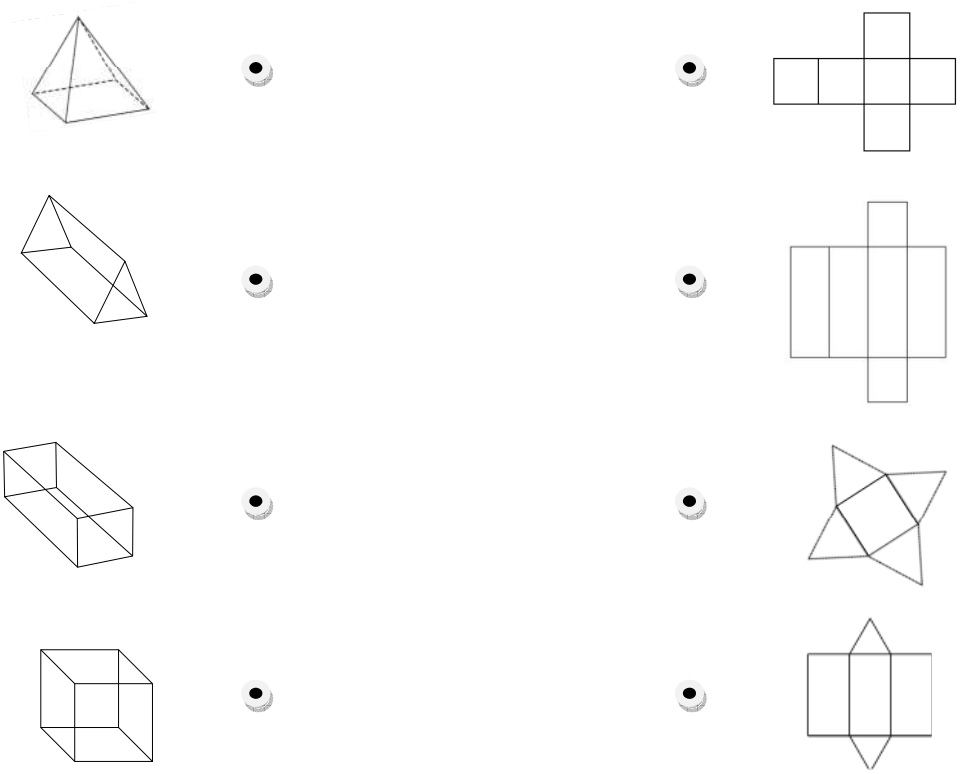

DIRECTIONS: Match the nets of each solid.

Copyright 2012 www.schoolkid.ph All Rights Reserved. For Personal Use Only.