Name : _____

Topic: Math Readiness – Counting 1 to 5

SCHOOLKID.PH

http://www.schoolkid.ph

Contributor: RFAquino

Count the number of objects. Draw a line that matches the correct number count.

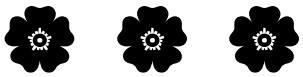	4
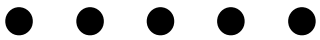	2
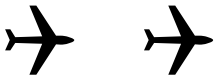	1
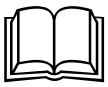	3
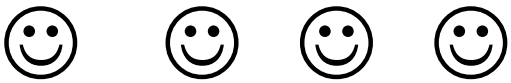	5

Copyright 2008 www.schoolkid.ph All Rights Reserved. For Personal Use Only.