Name : _____

Topic: Math – Comparing – Count, Size, Length, Height

SCHOOLKID.PH

http://www.schoolkid.ph

Contributor: RFAquino

Directions: Look at the pictures. Put a ✓ on the correct object that is being asked for.

1.

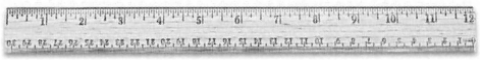

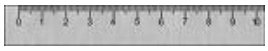

Which is longer ?

2.

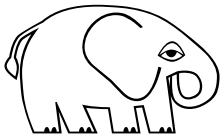

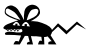

Which is bigger?

3.

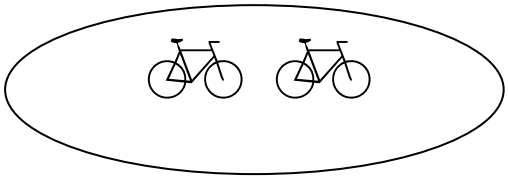

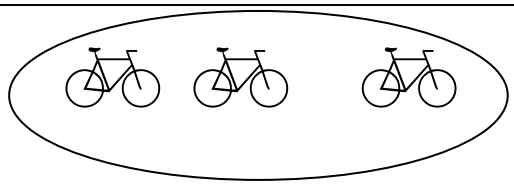

Which has more ?

4.

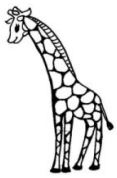

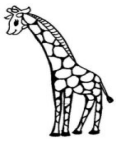

Which is taller ?

5.

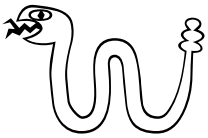

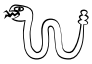

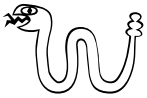

Which is smallest ?

Copyright 2008 www.schoolkid.ph All Rights Reserved. For Personal Use Only.