Name : _____

Topic: Math – Addition 0 to 9

SCHOOLKID.PH
http://www.schoolkid.ph
Contributor: RFAquino

Directions : Solve the equation.

4 + 3 = ____	6 + 2 = ____
9 + 0 = ____	
5 + 5 = ____	8 + 3 = ____
4 + 7 = ____	
7 + 7 = ____	9 + 2 = ____
0 + 4 = ____	

Let's Add !

Copyright 2008 www.schoolkid.ph All Rights Reserved. For Personal Use Only.