Name : _____

Topic: Math – Money : Identifying Bills and Coins

SCHOOLKID.PH
http://www.schoolkid.ph

Contributor : RFAquino

Directions: Draw a line to match the coins with the correct value.

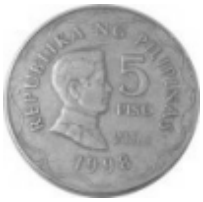	10 ¢
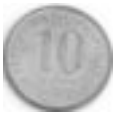	25 ¢
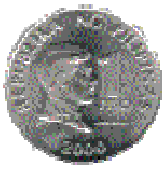	₱ 5
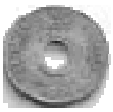	5 ¢
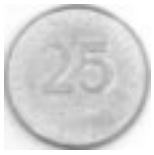	₱ 10
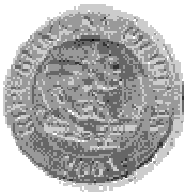	₱ 1

Copyright 2008 www.schoolkid.ph All Rights Reserved. For Personal Use Only.