Name : _____

SCHOOLKID.PH

Topic: Math – Money : Finding appropriate bill or coin to buy

http://www.schoolkid.ph

Contributor : Dada De Guzman

Directions: Look at how much each item costs. Put a check on the coin/bill that can be used to buy them.

| | |
|---|---|
| 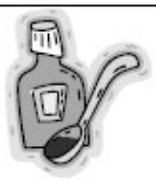 P120 | 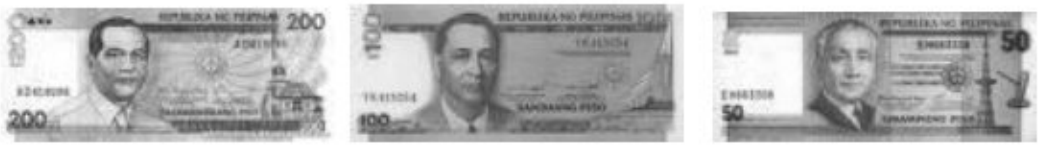 |
| 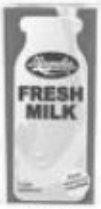  P76 | 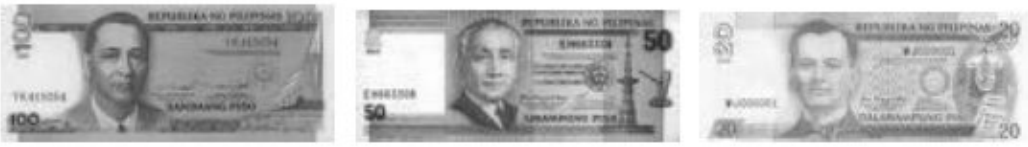 |
| 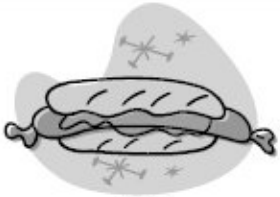 P37 | 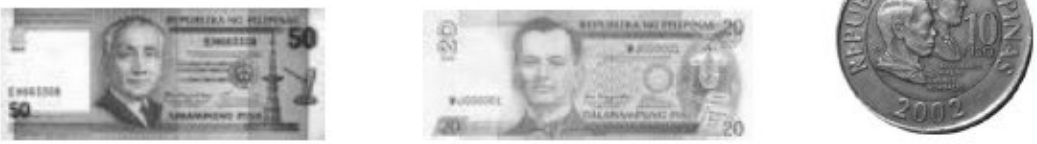 |
| 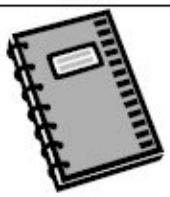 P5 | 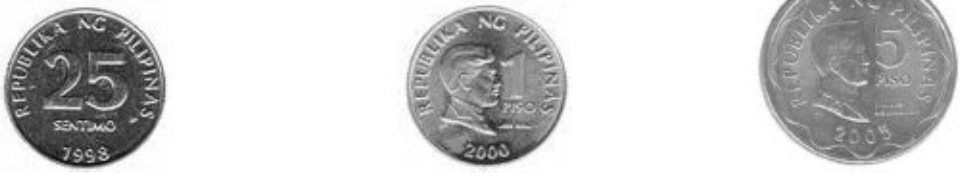 |
| 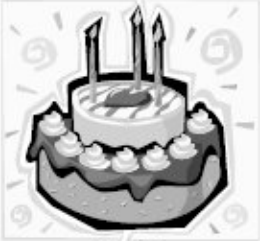 P250 | 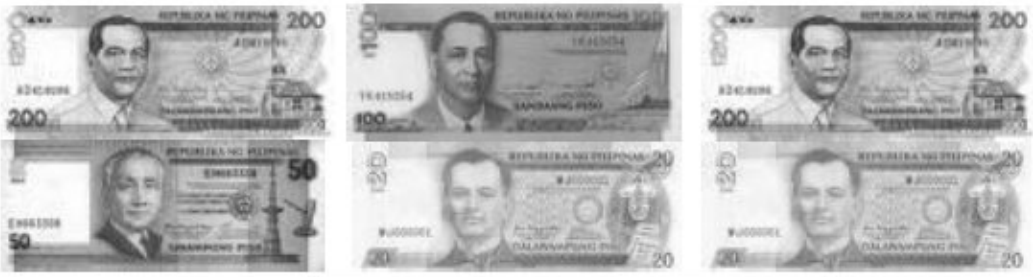 |

How many 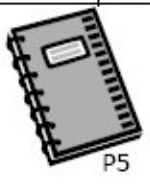 P5 can you buy with 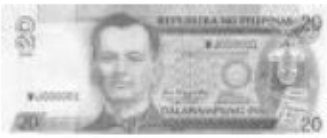 ? _____

How many 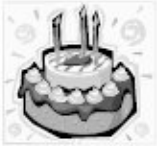 can you buy with 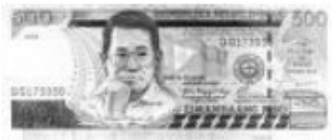 ? _____

Copyright 2009 www.schoolkid.ph All Rights Reserved. For Personal Use Only.