Name : _____

SCHOOLKID.PH

Topic: Math – Money : Finding appropriate bill or coin to buy

http://www.schoolkid.ph

Contributor : Dada De Guzman

Directions: Look at each object. Cross out the coins or bills that **CANNOT** be used to buy it.

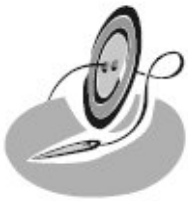 50¢	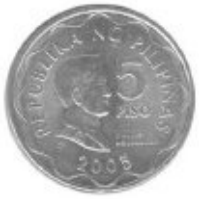 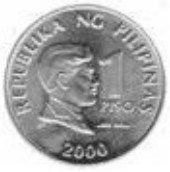 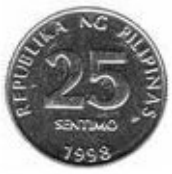
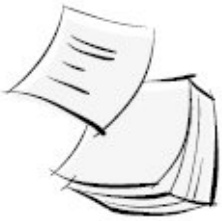 P10	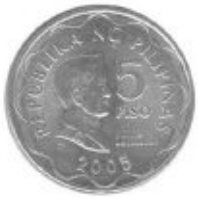 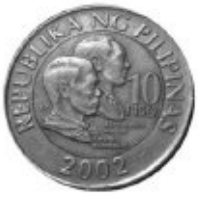 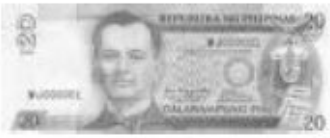
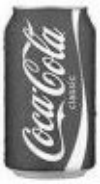 P20	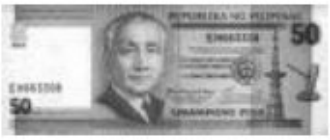 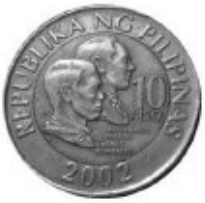 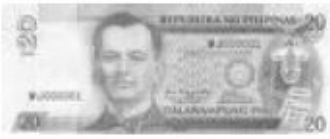
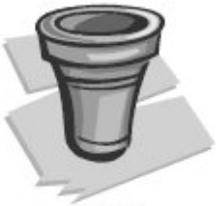 P45	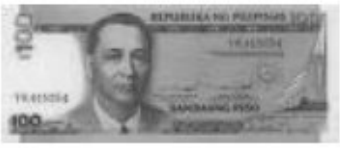 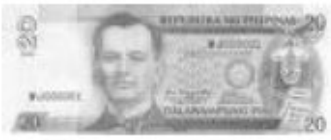 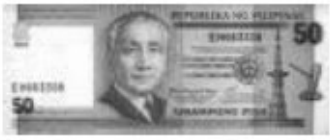
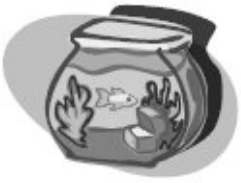 P450	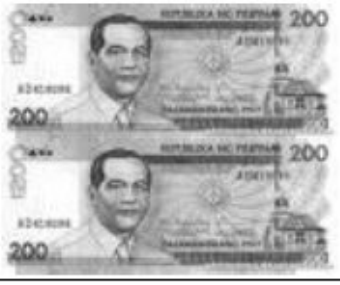 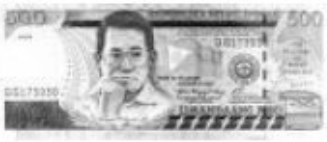 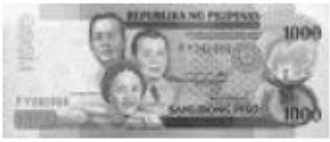

Copyright 2009 www.schoolkid.ph All Rights Reserved. For Personal Use Only.