Name : _____

SCHOOLKID.PH

http://www.schoolkid.ph

Topic: Math – Money : Finding appropriate bill or coin to buy

Contributor : RFAquino

Directions: Look at how much each item costs. Put a check (✓) on the correct coin or bill that can be used to buy the item.

1. 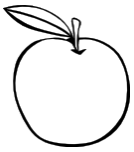 ₱10	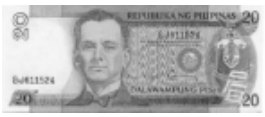 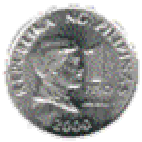 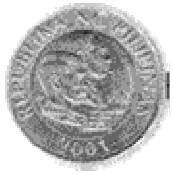
2. 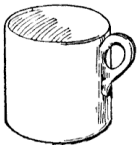 ₱45	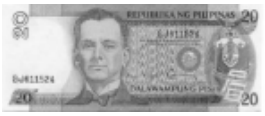 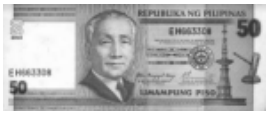 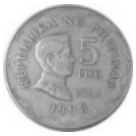
3. 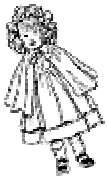 ₱150	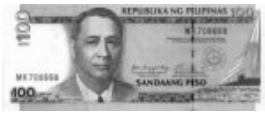 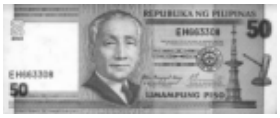 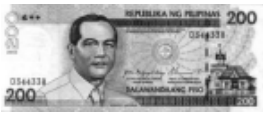
4. 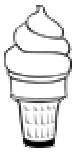 ₱3	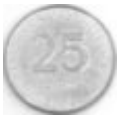 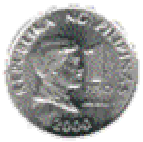 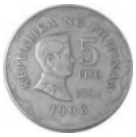
5. 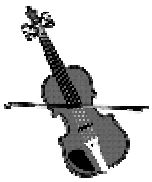 ₱550	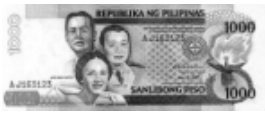 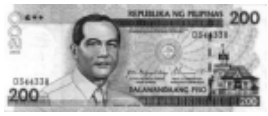 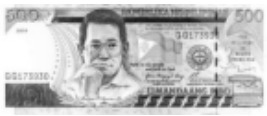
6. 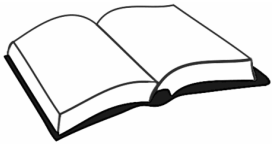 ₱15	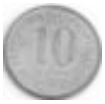 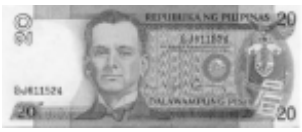 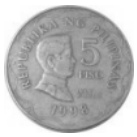

Copyright 2009 www.schoolkid.ph All Rights Reserved. For Personal Use Only.